Name: _____

Class: _____

CHAPTER TEST

Chapter 5 Approaches to problem solving

Section	Number of questions	Number of questions to be answered	Number of marks	Marks achieved
A	15	15	15	
B	5	5	25	
Total			40	

Grade: _____

Scale:

A+	36–40	A	32–35	B	28–31	C	24–27	D	20–23	E	11–19	UG	0–10

INSTRUCTIONS

Write your **name** and **class** in the space provided above. All written responses must be in English.

MATERIALS

- Question book of 9 pages.
- Students are permitted to bring into the examination room: pens, pencils, highlighters, erasers, sharpeners and rulers.
- Students are **NOT** permitted to bring into the examination room: blank sheets of paper and/or white out liquid/tape.
- Calculators are **NOT** permitted in this examination.
- Students are **NOT** permitted to bring mobile phones and/or any other unauthorised electronic devices into the examination room.

© Cengage Learning Australia Pty Limited 2016

Section A

Multiple-choice questions

INSTRUCTIONS FOR SECTION A

- Circle the correct answer in pencil for multiple-choice questions.
- Choose the response that is **correct** or that **best answers** the question.
- A correct answer scores 1 and an incorrect answer scores 0.
- Marks will **not** be deducted for incorrect answers.
- No marks will be given if more than one answer is given for a question.

1 You can tell a project from a normal daily task because it:

A requires several people to work together.

B has a finite lifetime.

C must be finished on time.

D must be managed.

2 A milestone in a project is:

A any task that takes little time.

B a very important task.

C a point of major progress.

D a task that depends on another task to finish first.

3 The type of chart used to plan projects in Computing is a:

A Entity–relationship diagram

B Gantt chart.

C User-flow diagram

D Flowchart

4 In a project, what is 'slack time'?

A Holidays

B Coffee breaks and lunch times

C When workers are being lazy

D The amount of time a task can run overtime before affecting later tasks

5 In a project, what is 'lag time'?

A An enforced delay before a task can begin

B When a task begins late

C How long a task runs overtime

D The time it takes for a task to get underway

© Cengage Learning Australia Pty Limited 2016

6 In a project, what is the 'critical path'?

A The most important tasks in the project

B The series of tasks from beginning to end with no slack in them

C A list of tasks that cannot be allowed to fail

D Tasks that people have criticised

7 What is a 'contingency plan'?

A Pre-planned responses to problems and disasters

B The plan for how to carry out a task

C An evacuation plan

D What to do if a task runs overtime

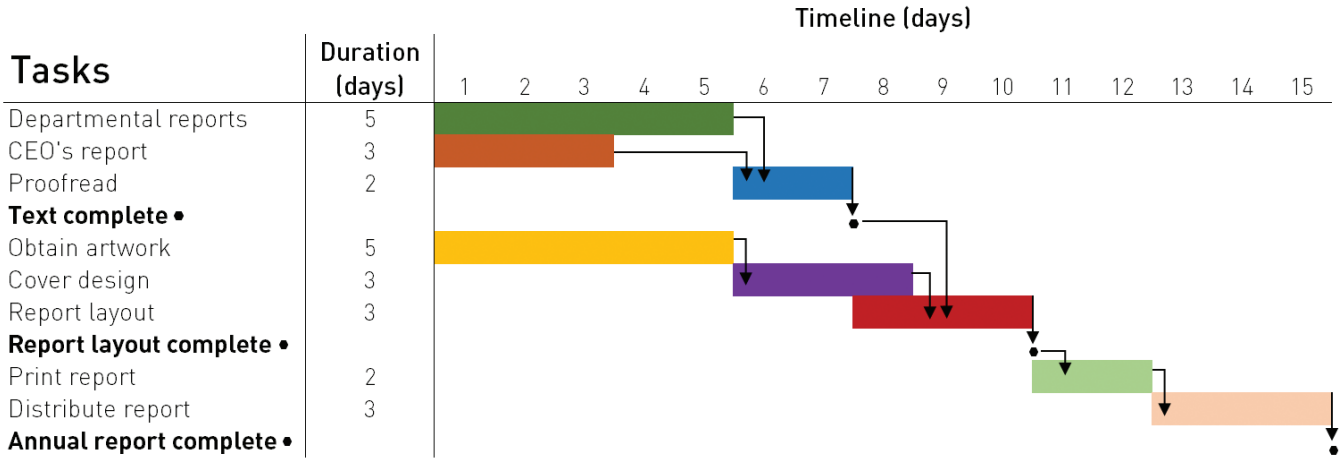

Use the figure below to answer Questions 8–10.

8 How much slack does the 'CEO's Report' task have?

A None

B 1 day

C 2 days

D 3 days

9 What do the symbols after days 7, 10 and 15 represent?

A Problems in the project

B Rest periods

C Meeting times

D Milestones

© Cengage Learning Australia Pty Limited 2016

10 The arrows in the diagram mean that:

A the task at the start of the arrow is dependent on the task at the end of the arrow.

B the task at the end of the arrow is dependent on the task at the start of the arrow.

C the two tasks are related.

D the project moves in the direction of the arrow.

11 Keeping track of file versions is important so that:

A a team can tell which version of a document is the latest.

B people can work on outdated information.

C users can tell which files are spreadsheets and which are databases.

D the *Privacy Act 1988* is obeyed.

12 An ethical dilemma occurs when:

A a law is broken.

B someone must make a tough decision.

C you have doubts about which is the best, most morally appropriate course of action.

D someone feels guilty about their actions.

13 A website's architecture may be designed using:

A a layout diagram.

B a site map.

C a flowchart.

D an IPO chart.

14 A possible problem of using icons in webpages is that:

A they are slow to download.

B they are slower to interpret than text.

C they make a webpage look old and out of date.

D their meaning may be unclear to users.

15 An example of consistency in a website is:

A putting a link to the homepage in the same place on every page.

B running a spell-check on every page.

C putting the same content on every page.

D using a variety of formatting on each page to keep it interesting.

© Cengage Learning Australia Pty Limited 2016

Section B

Short-answer questions

INSTRUCTIONS FOR SECTION B

Answer **all** questions in the spaces provided.

ANZ

Search...

Australia | Find a branch / ATM | Help | Contact us

Personal | Small Business | Corporate | About us

Bank accounts

- Help me select an account
- Everyday accounts
- Visa Debit card
- Savings accounts
- Term deposits
- Esanda Term Deposits
- Compare savings accounts
- Open a new bank account
- Existing ANZ account holders
- Deceased estates
- Unclaimed monies
- Calculators and tools

ANZ Bank Accounts

Whether you need an everyday banking account, a savings account to help you reach a goal, or you are looking for a term deposit to invest your savings.

We have a range of bank accounts that could help make your banking easier.

Everyday bank accounts

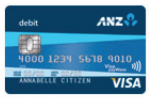

- ANZ Access Advantage
- Visa Debit card

Savings accounts

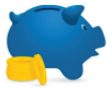

- ANZ Online Saver
- ANZ Progress Saver
- Savings calculator

Term deposits

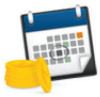

- ANZ Term Deposit
- Term deposit calculator
- Esanda Term Deposit

Moving to Australia

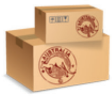

- Get organised, we can help you set up your accounts before you move

Transfer your accounts to ANZ

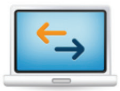

- Open an ANZ bank account and use our online switching service

Existing customer centre

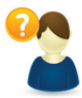

- FAQs and how to..

+ **Important information**

You need Adobe Reader to view PDF files. You can download Adobe Reader free of charge.

Internet Banking

Log on

Register | Demo | Security

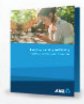

Everyday Banking and Savings Brochure

Find out more

(PDF 268kB)

Existing ANZ customer

- Existing ANZ account holder centre

Apply now

- Contact us
- Apply online
- Locate your nearest branch or ATM

Quicklinks

- Online statements
- Moving to Australia
- Government guarantee on deposits
- Security

Calculators and tools

- Budget planner
- Savings calculator
- Term deposit calculator

Interest rates, fees and charges

- View interest rates
- View fees and charges

© Cengage Learning Australia Pty Limited 2016

1 Referring to the screenshot on page 5, identify five examples of the use of navigation.

(5 marks)

ANZ

Search...

Australia | Find a branch / ATM | Help | Contact us

Personal | Small Business | Corporate | About us

Banking for your business

- Businesses - turnover $5M to $40M
- Corporates - turnover $40M to $400M
- Large corporates - turnover more than $400M
- Financial Institutions

Do more than bank across Asia Pacific. Do business.

Find out more

Choose ANZ, and you will be partnering with a bank that believes in personalised service. We give every client a dedicated Relationship Manager who will listen to you, and take the time to understand your business and your goals.

Whether your business is large or small, your relationship manager will speak for the whole bank, and act as a single point of access across ANZ's geographies and specialist businesses.

Businesses - turnover $5 million to $40 million

- Specialist business segments
- Products and services for businesses

- Businesses - turnover $5M to $40M

Corporates - turnover $40 million to $400 million

- Industry expertise
- Products and services for corporates

- Corporates - turnover $40 million to $400 million

Large corporates - turnover more than $400 million

- Industry expertise
- Products and services for large corporates

- Large corporates - turnover more than $400 million

Based outside Australia

- New Zealand
- Asia/Pacific
- Europe/USA/UAE

- Based outside Australia

Specialist industry segments

- Financial Institutions
- Financial Institutions - products and services
- Rural banking

ANZ Transactive

Log on

Demo | Security

Asia is very different. Fortunately we're the same

Find out more

Interest rates, fees and charges

- Fees, taxes and terms
- Market rates
- Interest rates

News and publications

- Client publications

Quicklinks

- Clearing services
- Based outside Australia?
- Commonly used forms

2 **a** Identify one way the webpage above protects the information of users.

(1 mark)

b Comment on the appropriateness of the choice of graphics used for the sections for 'Businesses', 'Corporates', 'Large Corporates' and 'Based outside Australia'.

(2 marks)

c Identify two facilities on the page that are not promotional, but provide helpful services so visitors can use the site more effectively.

(2 marks)

© Cengage Learning Australia Pty Limited 2016

3 Websites are now the norm for a business of any size.

a Explain three ways that having a public website makes a business more efficient.

(3 marks)

b Explain two ways that having a public website makes a business more effective.

(3 marks)

4 **a** Identify three factors that web and app designers must consider when producing websites that may be viewed on mobile devices such as smartphones or tablets.

(3 marks)

© Cengage Learning Australia Pty Limited 2016

b Identify two examples of how a website can be designed with tolerance.

(2 marks)

5 **a** Distinguish between using checkboxes (tickboxes) and radio buttons for data entry.

(2 marks)

b In a database, you want users to enter their date of birth. Suggest an efficient way of getting a valid date. Justify your choice.

(3 marks)

© Cengage Learning Australia Pty Limited 2016